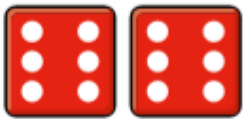

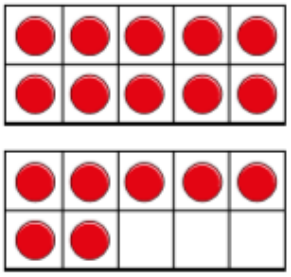

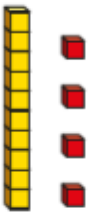

Match the picture to the numeral.

12 14 17

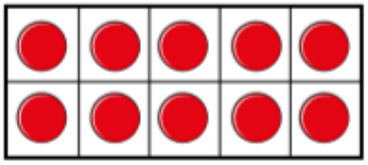

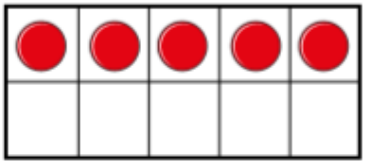

Here is a number.

a) What is the number?

Circle 10 then count on to find the amount.

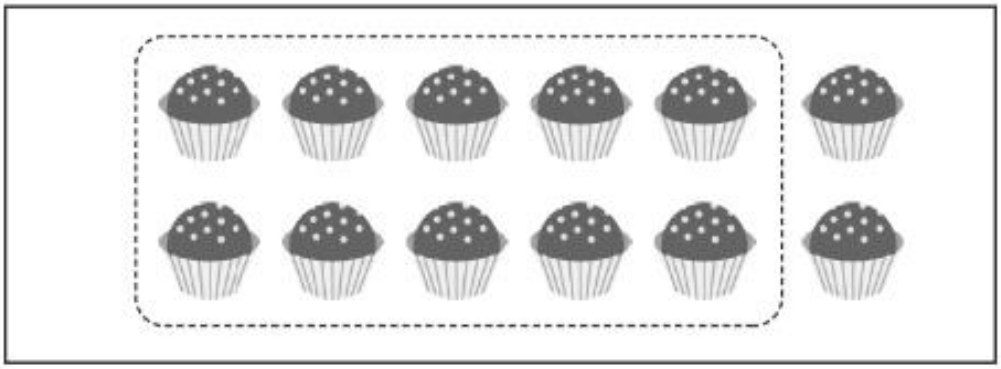

12

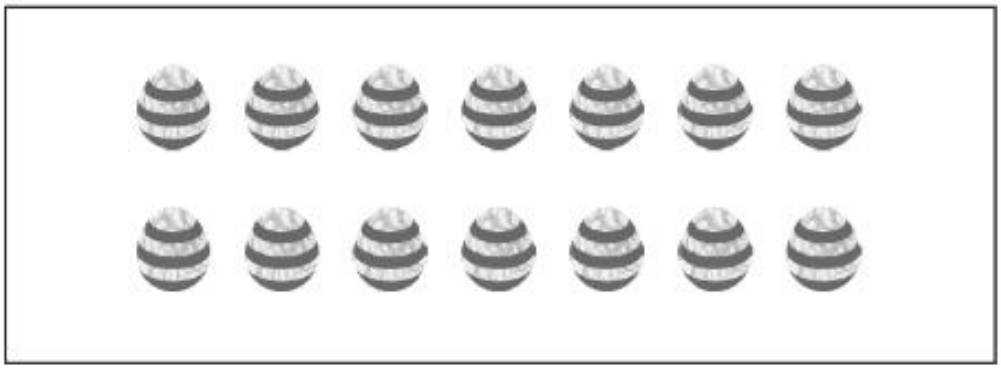

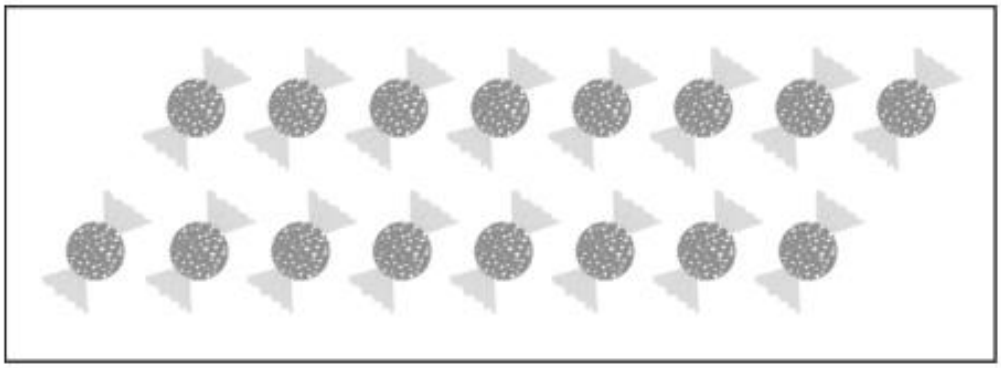